Calculations With Money - Questions

Key Stage 2: 2003 Paper A

1.

6 This table shows how many journeys a taxi driver made on five days and how much money he collected.

	number of journeys	money collected
Monday	23	£85
Tuesday	36	£112
Wednesday	18	£69
Thursday	31	£124
Friday	35	£109

How much money did he collect on the day that he made the most journeys?

£

6a

1 mark

Key Stage 2: 2003 Paper A

2.

8

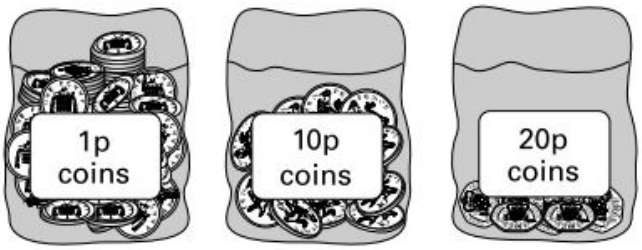

Each of these bags contains **£1.60**

Each bag contains only one type of coin.

Complete this table to show how many coins are in each bag.

One has been done for you.

Type of coin	Number of coins
1p	**160**
10p	
20p	

8

1 mark

Key Stage 2: 2003 Paper A

3.

26

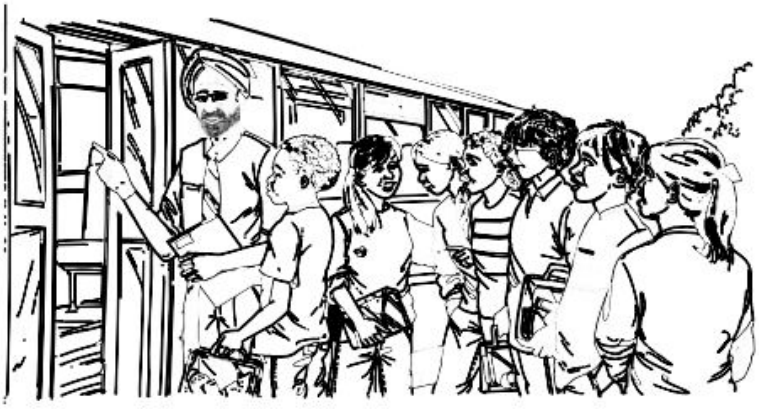

30 children are going on a trip.

It costs **£5** including lunch.

Some children take their own packed lunch.
They pay only **£3**

The 30 children pay a total of **£110**

How many children are taking their own packed lunch?

Show your **working**. You may get a mark.

children

26i

26ii

2 marks

Key Stage 2: 2003 Paper B

1.

9 These are the prices in a fish and chip shop.

Fish		£1.95
Chips	small bag	55p
	large bag	70p
Peas		38p

Luke has **£3**

He wants to buy one fish, peas and two large bags of chips.

How much **more** money does he need?

Show your **method**. You may get a mark.

9i

9ii

2 marks

Key Stage 2: 2003 Paper B

2.

21

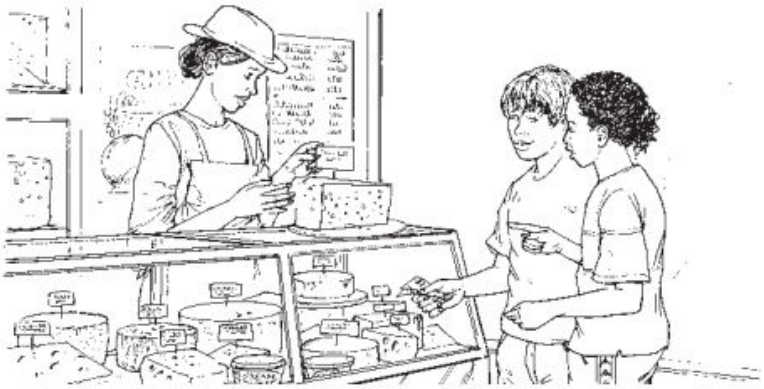

Cheddar cheese costs £7.50 for 1kg.

Marie buys 200 grams of cheddar cheese.

How much does she pay?

£

21a

1 mark

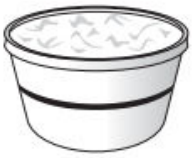

Cream cheese costs £3.60 for 1kg.

Robbie buys a pot of cream cheese for 90p.

How many grams of cream cheese does he buy?

Show your **method**. You may get a mark.

grams

21bi

21bii

2 marks

Key Stage 2: 2004 Paper A

1.

3

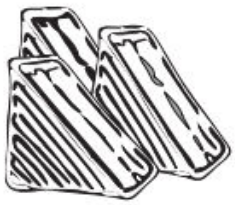

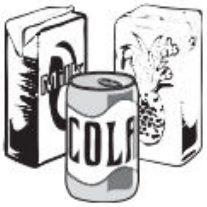

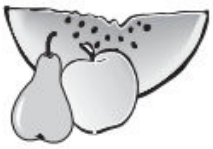

These are the prices of sandwiches, drinks and fruit.

Sandwiches		Drinks		Fruit	
cheese	£1.45	milk	55p	apple	15p
tuna	£1.70	cola	45p	pear	20p
salad	£1.20	juice	65p	melon	25p

Shereen buys a **tuna** sandwich, **milk** and a **pear**.

How much does she pay?

3a

1 mark

Mike has 80p to spend on a **fruit** and a **drink**.

What **two** things can he buy for exactly **80p**?

. . . . . and . . . . . .

3b

1 mark

Key Stage 2: 2004 Paper A

2.

10

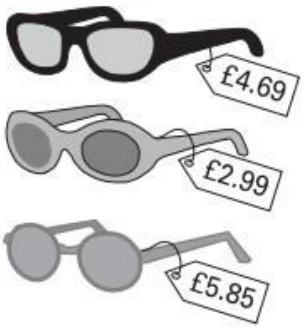

A shop sells three types of sunglasses.

What is the **difference** in price between the **most** expensive and **least** expensive sunglasses?

£

10a

1 mark

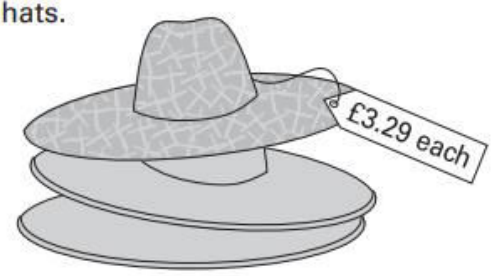

The shop also sells sun hats.

Ryan buys the **£4.69 sunglasses** and a **sun hat**.

Show your **working**. You may get a mark.

10bi

10bii

2 marks

Key Stage 2: 2004 Paper B

1.

9

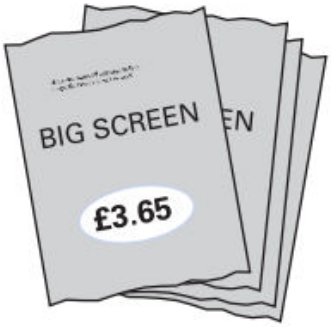

Cinema tickets cost **£3.65** each.

Hannah buys **4 tickets**.

How much does Hannah pay?

£

9a

1 mark

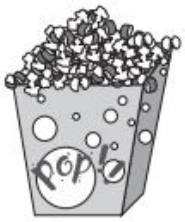

popcorn
£1.95

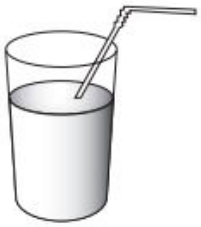

milkshake
£1.25

Nico buys a **box of popcorn** and **two milkshakes**.

How much does Nico spend **altogether**?

Show your **method**. You may get a mark.

£

9bi

9bii

2 marks

Key Stage 2: 2004 Paper B

2.

13

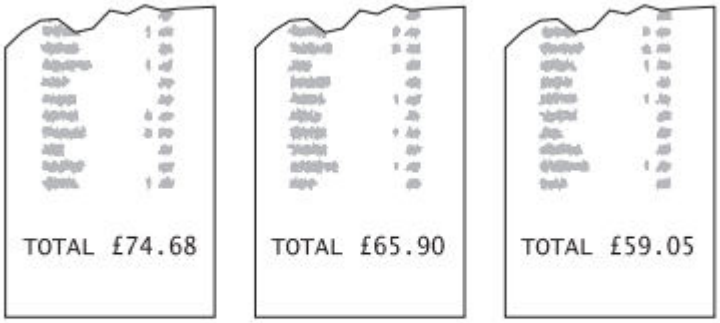

Here are three supermarket bills.

Tom rounds each bill **to the nearest £10** and then adds them up.

What is the total amount that Tom gets?

£

13a

1 mark

Mary adds up the three bills **exactly**.

What is the difference between her total and Tom's total?

Show your **method**. You may get a mark.

13bi

13bii

2 marks

Key Stage 2: 2005 Paper A

1.

7

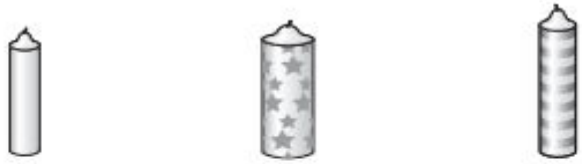

A shop sells candles.

plain candles 35p each | star candles 60p each | stripe candles 85p each

Sapna buys **4** star candles and **2** stripe candles.

How much does she pay **altogether**?

Show your **working**. You may get a mark.

Special offer
Buy 10 candles and get 50p off.

Josh buys **10** plain candles in the special offer.

How much does he pay for the 10 candles?

£

Key Stage 2: 2005 Paper B

1.

1 Write these prices in order from smallest to largest.

99p £10.50

£0.75 £9 £2.05

smallest largest

1 mark

Key Stage 2: 2005 Paper B

2.

4

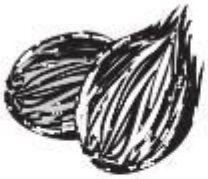

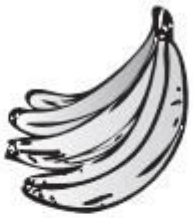

These are the prices of coconuts and bananas.

coconuts
78p each

bananas
£1.20 for 1kg

Josh buys **one coconut** and **half a kilogram** of **bananas**.

How much does he spend altogether?

Show your **method**. You may get a mark.

£

4ai

4aii

2 marks

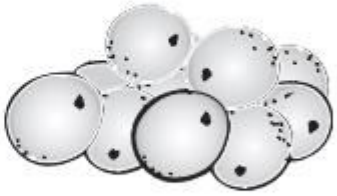

Oranges cost **25p** each.

How many oranges can Josh buy for **£1.50**?

4b

1 mark

Key Stage 2: 2006 Paper B

1.

6

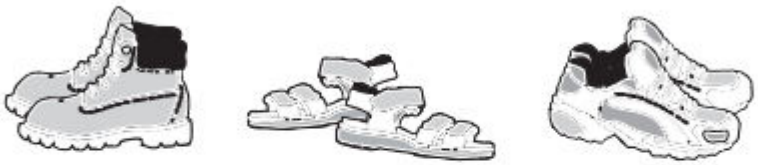

These are the prices in a shoe shop.

boots	sandals	trainers
£45.50	£12.75	£34.99

How much **more** do the boots cost than the trainers?

£ _____ 6a

1 mark

Rosie buys a pair of trainers and a pair of sandals.

How much change does she get from **£50**?

Show your **method**. You may get a mark.

£ _____ 6bi

6bii

2 marks

Key Stage 2: 2006 Paper B

2.

8

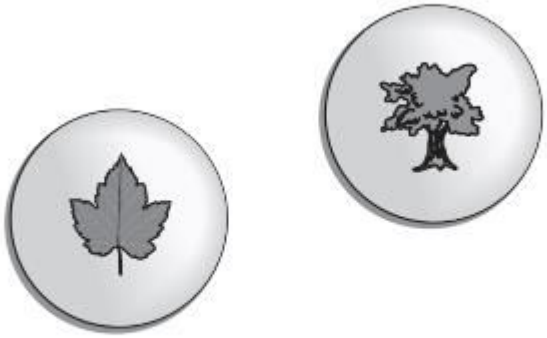

Forest School sells badges for charity.

For each badge sold, **£1.20** is given to a charity.

How much does the charity get when **12** badges are sold?

£ _____ 8a

1 mark

If the charity got **£24**, how many badges were sold? _____ 8b

1 mark

Key Stage 2: 2007 Paper A

1.

6

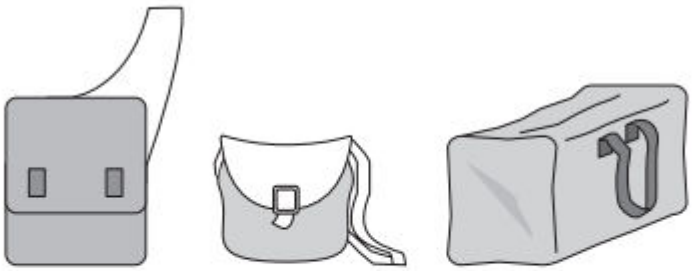

Here are three bags in a shop.

A £11.50 B £14.65 C £16.50

How much does bag B cost to the nearest pound?

£ _____

1 mark

Jamie buys bag A and bag C.

How much change does he get from £40?

Show your **working**. You may get a mark.

£ _____

2 marks

Key Stage 2: 2007 Paper A

2.

9

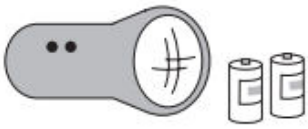

A torch costs £7.65

Kate buys a torch and **two** batteries.

She pays £8.75 altogether.

How much does **one** battery cost?

Show your **working**. You may get a mark.

9i

9ii

2 marks

Key Stage 2: 2007 Paper A

3.

18

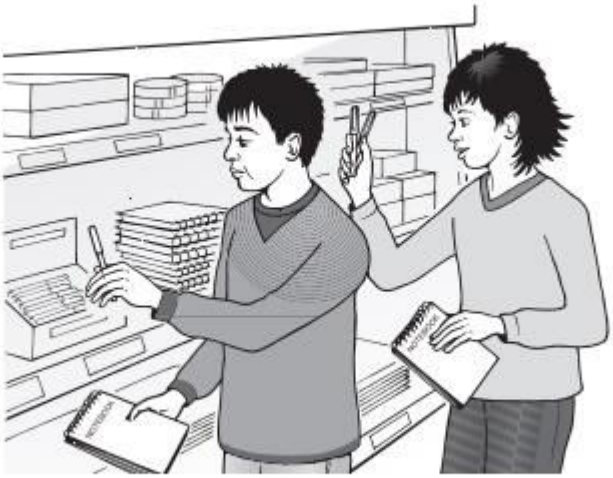

A shop sells notebooks and pens.

Hassan bought **a notebook** and **a pen**.
He paid **£1.10**

Kate bought **a notebook** and **2 pens**.
She paid **£1.45**

Calculate the cost of **a notebook**.

Show your **working**. You may get a mark.

18i

18ii

2 marks

Key Stage 2: 2007 Paper B

1.

7 Here are some amounts of money.

Circle **all** the amounts that can be made with **three** coins.

71p 72p 73p 74p 75p

7

1 mark

Key Stage 2: 2007 Paper B

2.

17

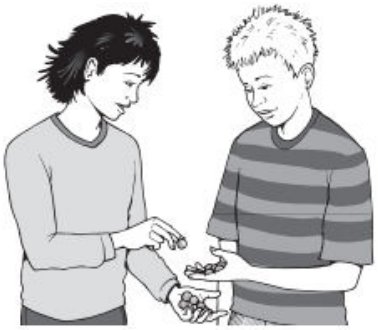

Kate and Jamie each have some money.

Altogether they have **£1.50**

Kate gives Jamie **10p** so that they both have the same amount.

How much money did each have at the start?

Show your **method**. You may get a mark.

Kate had ____ **p** Jamie had ____ **p**

17i

17ii

2 marks

Key Stage 2: 2007 Paper B

3.

21

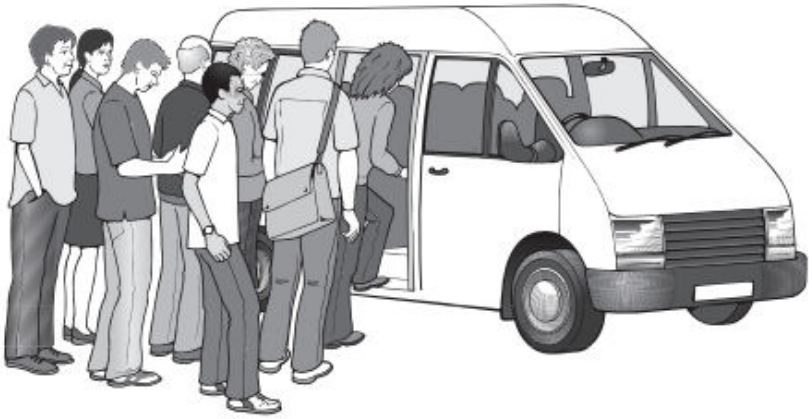

The cost for using a minibus is £1.36 for each kilometre.

8 friends go on a 114 kilometre journey.

They share the cost equally.

How much does each person pay?

Show your **method**. You may get a mark.

£

21i

21ii

2 marks

Key Stage 2: 2008 Paper A

1.

11

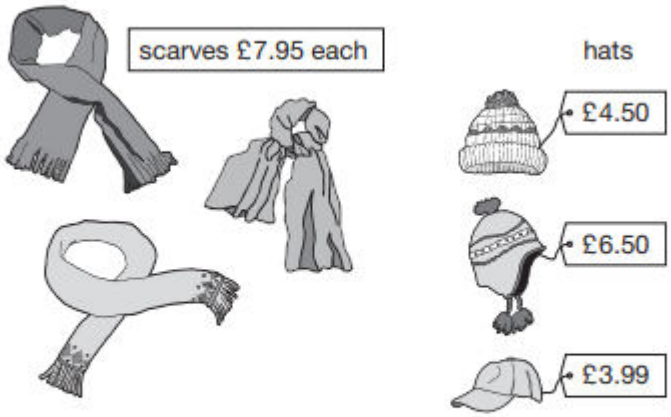

A shop sells scarves and hats.

Ben buys one of the scarves and the £4.50 hat.

How much change does he get from £20?

Show your **working**. You may get a mark.

£ _____ 11ai

_____ 11aii

2 marks

Emily buys **two** scarves and a hat.

What is the **most** she could pay?

£ _____ 11b

1 mark

Key Stage 2: 2008 Paper B

1.

4

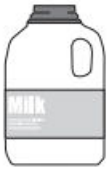

bottle of milk
39p

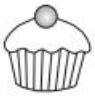

cake
29p

Ben buys **three** bottles of milk and **six** cakes.

How much does he spend altogether?

Show your **method**. You may get a mark.

£

4i

4ii

2 marks

Key Stage 2: 2008 Paper B

2.

7

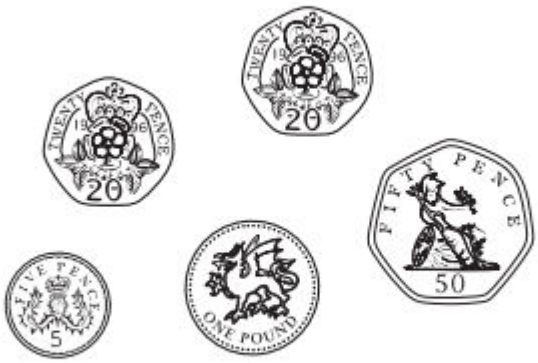

Emily has these coins.

How much more money does Emily need to make exactly £5?

£ _____ 7a

1 mark

Nisha has **thirty** 5p coins and **twenty** 10p coins.

How much money does she have altogether?

£ _____ 7b

1 mark

Key Stage 2: 2008 Paper B

3.

16

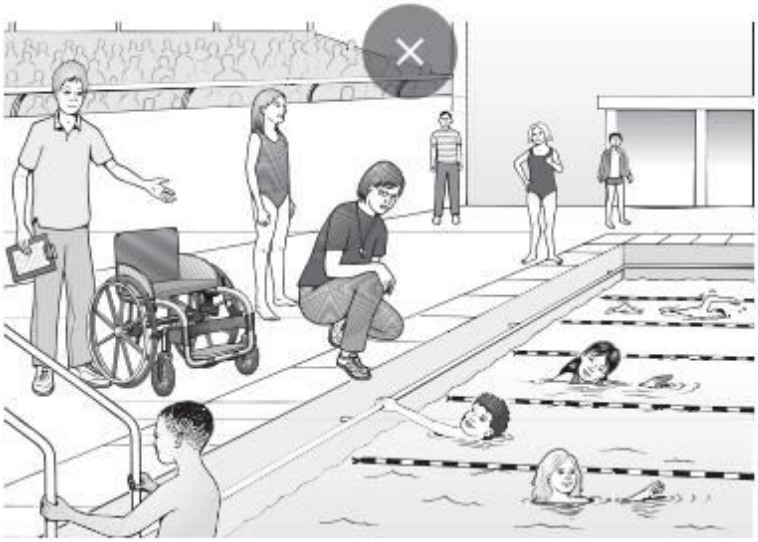

Emily, Ben and Nisha take part in a sponsored swim to collect money for charity.

Emily collects £2.75 **more** than Nisha.

Ben collects £15

Nisha collects £7 **less** than Ben.

Altogether how much money do the three children collect?

Show your **method**. You may get a mark.

£

16i

16ii

2 marks

Key Stage 2: 2008 Paper B

4.

18

Small peaches 15p each	Large peaches 25p each

Emily has £5 to spend on peaches.

She decides to buy only small peaches or only large peaches.

How many **more** small peaches than large peaches can she buy for £5?

Show your **method**. You may get a mark.

18i

18ii

2 marks

Key Stage 2: 2009 Paper A

1.

11

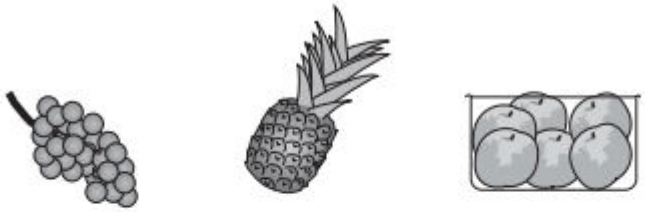

Amir and Lara buy some fruit.

grapes	pineapples	peaches
£2.50 for 1 kilogram	£1.40 each	£1.99 for a box

Amir buys 2 pineapples and a box of peaches.

How much does he pay?

£ _____ 11a

1 mark

Lara buys half a kilogram of grapes and one pineapple.

How much change does she get from £5?

Show your **working**. You may get a mark.

£ _____ 11bi

11bii

2 marks

Key Stage 2: 2009 Paper B

1.

5

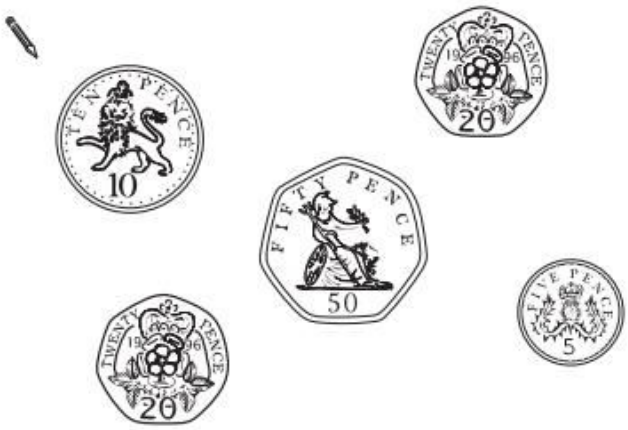

Here are five coins.

5

1 mark

Stefan takes two coins and Lara takes the other three coins.

Stefan takes **15p more** than Lara.

Tick (✓) the two coins Stefan takes.

Key Stage 2: 2009 Paper B

2.

10

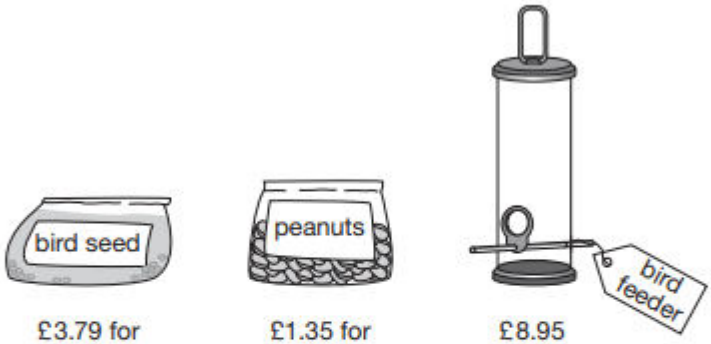

A shop sells food for birds.

£3.79 for a bag | £1.35 for a bag | £8.95 each

Lara has £10 to spend on peanuts.

How many bags of peanuts can she get for £10?

10a

1 mark

Amir has £20

He wants to buy a bird-feeder and 4 bags of bird seed.

How much **more** money does he need?

Show your **method**. You may get a mark.

£

10bi

10bii

2 marks

Key Stage 2: 2010 Paper A

1.

1 Write these prices in order, starting with the smallest.

72p £2.70 £0.27 £7.20 £2.07

smallest

1 mark

Key Stage 2: 2010 Paper A

2.

4 Liam, Sarah and Amy buy lunch at a salad bar.

salad bar			
Salads		Desserts	
cheese	£1.20	banana	25p
egg	90p	apple pie	50p
tuna	£1.60	yogurt	35p

Liam has £2.50 to spend.

He buys a tuna salad and an apple pie.

How much money has he got left?

p

4a

1 mark

Sarah buys a cheese salad and a yogurt.

Amy buys an egg salad.

How much **more** does Sarah pay than Amy?

Show your **working.** You may get a mark.

4bi

4bii

2 marks

Key Stage 2: 2010 Paper A

3.

12

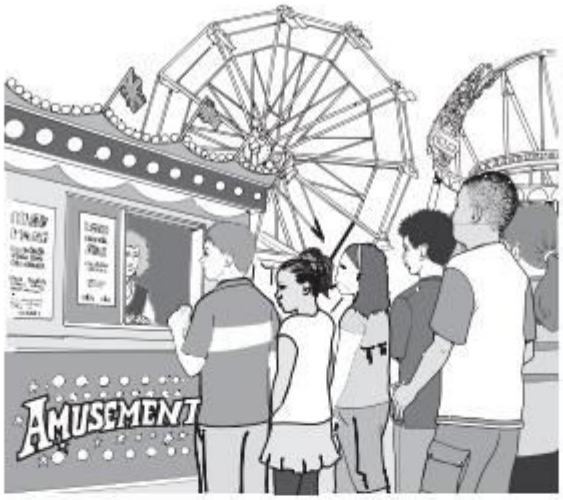

Big Wheel £2.50 each ride	Rollercoaster £1.50 each ride

Liam spends £14 altogether on the Big Wheel and the Rollercoaster.

He goes on the Big Wheel twice.

How many times does he go on the Rollercoaster?

Show your **working.** You may get a mark.

2 marks

Key Stage 2: 2010 Paper A

4.

15

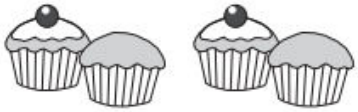

An iced cake costs 10p more than a plain cake.

Sarah bought two of each cake.

They cost £1 altogether.

What is the cost of an **iced** cake?

Show your **working**. You may get a mark.

p

15i

15ii

2 marks

Key Stage 2: 2010 Paper B

1.

6

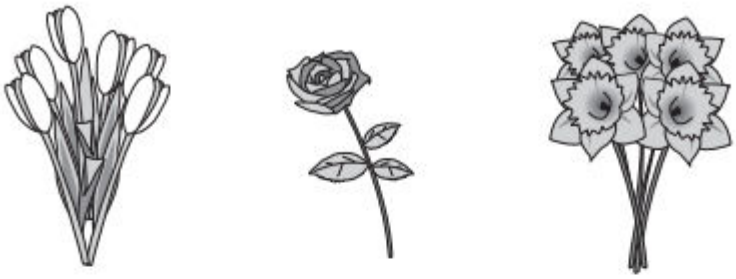

These are some prices in a flower shop.

tulips	roses	daffodils
£1.20 for a bunch	40p each	55p for a bunch

How many roses can you buy for exactly £2?

6a

1 mark

Amy buys **one** bunch of tulips and **three** bunches of daffodils.

How much does she pay **altogether**?

Show your **method.** You may get a mark.

£

6bi

6bii

2 marks

Key Stage 2: 2011 Paper B L6

1.

4

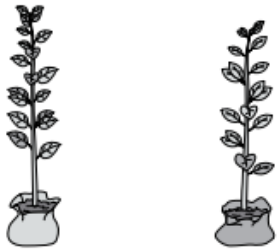

A farmer has £1200 to buy apple trees and pear trees.

Apple trees cost £24.75 each.

Pear trees cost £12.50 each.

He buys 35 apple trees.

How many pear trees can he buy with the money he has left?

Show your method

(2 marks)

Key Stage 2: 2011 Paper A

1.

4 Dev has five coins.

He has £1.60 altogether.

Write what the five coins could be.

4

1 mark

Key Stage 2: 2011 Paper A

2.

12

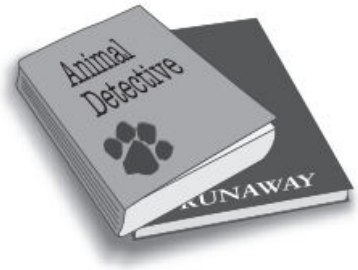

Dev and Joe each buy a book.

Dev pays with a £5 note and gets £1.05 change.

Joe's book costs £7

How much **more** does Joe's book cost than Dev's book?

Show your working

£

12i

12ii

2 marks

Key Stage 2: 2011 Paper B

1.

6

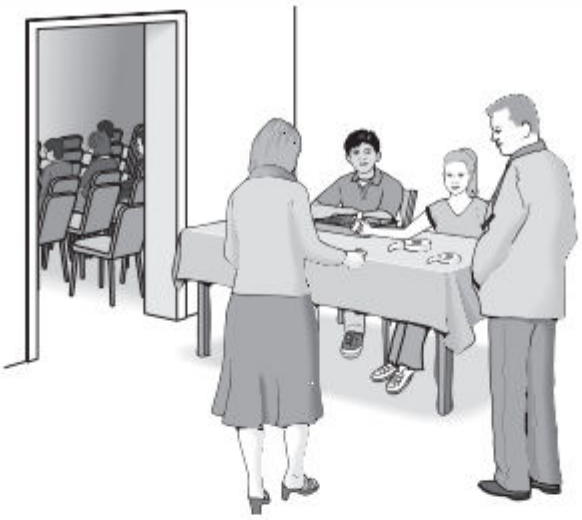

Tickets for a school play cost £2.75 each.

Dev sold 23 tickets.

How much ticket money did Dev collect?

£

6a

1 mark

Holly collected £77 altogether from selling tickets.

How many tickets did she sell?

6b

1 mark

Key Stage 2: 2012 Paper B L6

1.

5

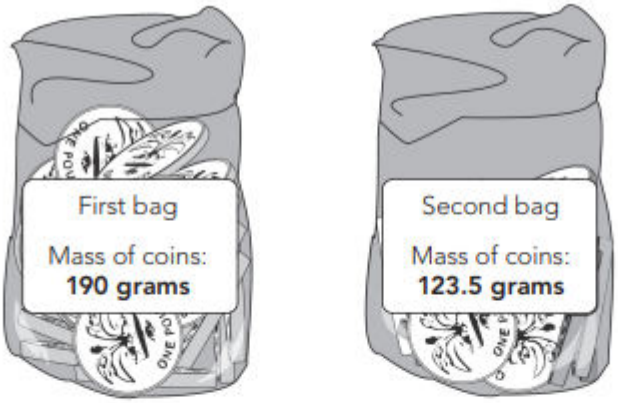

Here are two plastic bags of £1 coins.

The **first** bag contains **20** £1 coins.

How many £1 coins does the **second** bag contain?

Show your method

(2 marks)

Key Stage 2: 2012 Paper A

1.

12

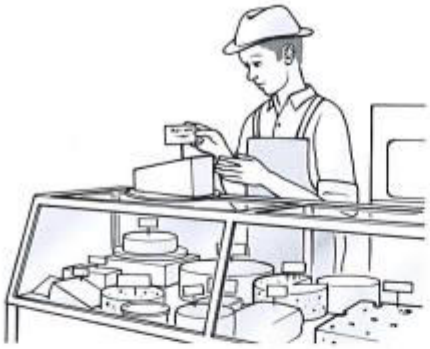

These are the prices of cheese in a shop.

Cheddar cheese
82p for 100 grams

Edam cheese
66p for 100 grams

Cottage cheese
45p for 100 grams

Mina buys **200g** of Cheddar cheese and **150g** of Edam cheese.

How much does she pay altogether?

Show your working

£

12ai

12aii

2 marks

Seb buys some cottage cheese for £1.35

How many grams of cottage cheese does he get?

g

12b

1 mark

Key Stage 2: 2012 Paper B

1.

3

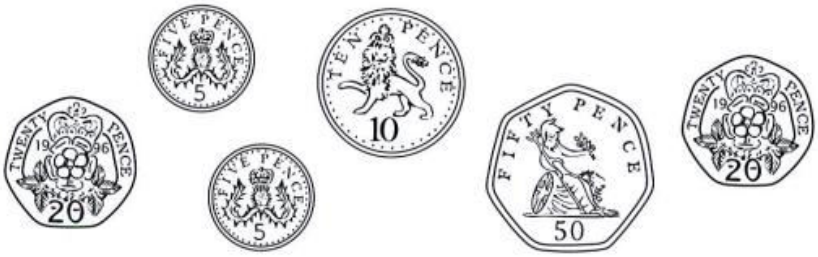

Mina and Seb share these coins so that they each have the **same** amount of money.

Mina chooses her coins first.

Seb takes the rest of the coins.

Which coins could Mina choose?

_____ 3

1 mark

Key Stage 2: 2012 Paper B

2.

22

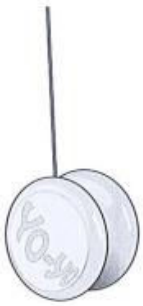

A school buys some yo-yos as prizes.

The yo-yos cost £4.25 each.

The school has **£40** to spend on prizes.

They buy as many yo-yos as they can.

How much money is left?

Show your method

22i

22ii

2 marks

Key Stage 2: 2013 Paper B L6

1.

10

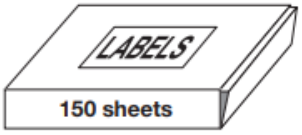

A box of sticky labels costs £33.50

There are 150 sheets of labels in the box.

There are 14 labels on each sheet.

What is the cost of one label **to the nearest penny**?

Show your method

p

2 marks

Key Stage 2: 2013 Paper A

1.

7 Megan and Chen are washing cars.

Megan gets £39 and Chen gets £55

They share what they get **equally** between them.

How much does each of them get?

Show your working

£

7i

7ii

2 marks

Key Stage 2: 2013 Paper A

2.

8

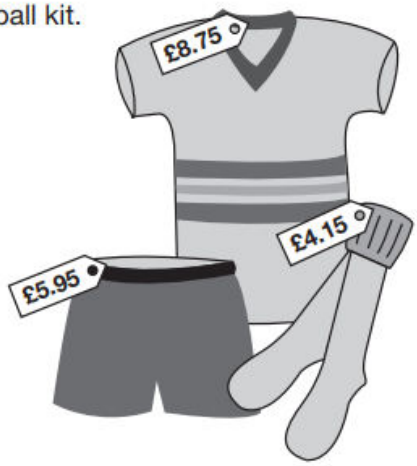

The table shows the cost of a new football kit.

Item	Cost
Shirt	£8.75
Shorts (1 pair)	£5.95
Socks (1 pair)	£4.15

Altogether, how much does the complete football kit cost?

£

8

1 mark

Key Stage 2: 2013 Paper A

3.

9 Here are some sentences about an amount of money.

Mark each sentence with a tick (✓) if it is correct.
Put a cross (✗) if it is not correct.

One has been done for you.

£1.03 can be made with exactly **1** coin.	✗
£1.03 can be made with exactly **2** coins.	☐
£1.03 can be made with exactly **3** coins.	☐
£1.03 can be made with exactly **4** coins.	☐

9

1 mark

Key Stage 2: 2013 Paper A

4.

16

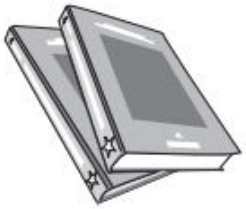

Alfie buys **two** books, each at the same price.

He pays with a £10 note and gets £2.30 change.

What is the cost of **one** book?

Show your working

£

16i

16ii

2 marks

Key Stage 2: 2013 Paper B

1.

7 Books are 25p each at a car boot sale.

Alfie wants to buy 12 books.

He only has £2.35

How much **more** money does Alfie need?

Show your method

7i

7ii

2 marks

Key Stage 2: 2013 Paper B

2.

17 A shop sells jars of honey and honey dippers.

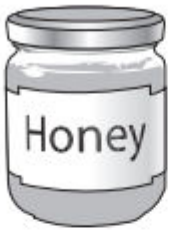

jar of honey

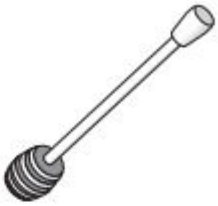

honey dipper

Chen bought **three** jars of honey and a dipper.

The total cost was £5.40

The dipper cost 75p.

How much did each jar of honey cost?

Show your method

1

1

2 marks

Key Stage 2: 2014 Paper B L6

1.

6

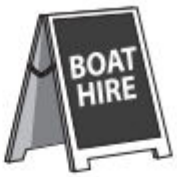

The cost to hire a boat on a lake is worked out using the information below.

Cost to hire a boat:
£4.50 per boat
and then
£3.50 per hour

(a) Four friends hire a boat for five hours.

They share the cost equally.

How much does **each** person pay?

Show your method

£

2 marks

(b) Chen's family hires a boat and pays a total of £15

How many hours did they have the boat for?

hours

1 mark

Key Stage 2: 2014 Paper A

1.

7

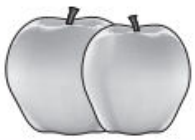

Liam buys **two** apples.

He pays with a £1 coin and gets 64p change.

How much does **one** apple cost?

Show your working

p

7i

7ii

2 marks

Key Stage 2: 2014 Paper A

2.

13 Chen and Megan each buy a sandwich.

Chen gets 5p change from £2

Megan gets £2.25 change from £5

How much **more** does Megan pay than Chen?

Show your working

13i

13ii

2 marks

Key Stage 2: 2014 Paper B

1.

7 Megan has 7 coins that make one pound.

The coins are of **only two** different kinds.

What are the 7 coins?

7

1 mark

Key Stage 2: 2015 Paper B L6

1.

2

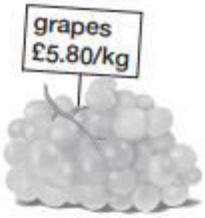

(a) 1 kilogram of grapes costs £5.80

Megan buys 700 grams of grapes.

How much does she pay?

£

1 mark

(b)

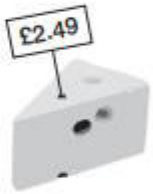

1 kilogram of cheese costs £13.50

Megan buys a piece of cheese costing £2.49

What is the mass of the cheese to the **nearest 100 grams**?

Show your method

g

2 marks

Key Stage 2: 2015 Paper A

1.

10

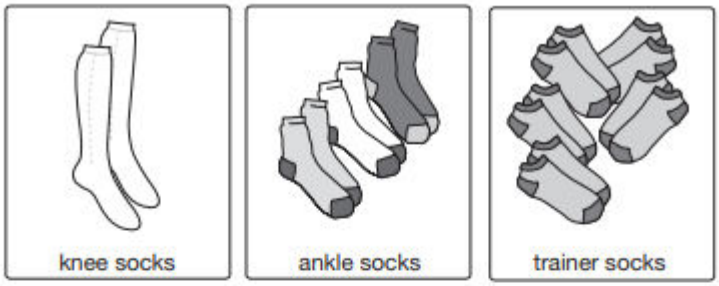

A shop sells pairs of socks.

1 pair for £5.45 **3 pairs** for £7.50 **5 pairs** for £8.50

Kirsty buys 1 pair of knee socks and 3 pairs of ankle socks.

She pays with a £20 note.

How much change does she get?

Show your working

10ai

10aii

2 marks

Amy spends £25.50 on trainer socks.

How many **pairs** of trainer socks does she get?

pairs

10b

1 mark

Key Stage 2: 2015 Paper A

2.

16 Liam has five coins.

Three of the coins add up to **30p**.

Three of the coins add up to **40p**.

All five coins add up to **£1**

What are the coins that Liam has?

p	p	p	p	p

16

1 mark

Key Stage 2: 2015 Paper A

3.

24

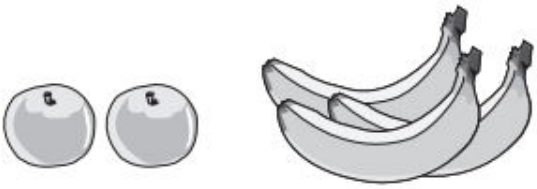

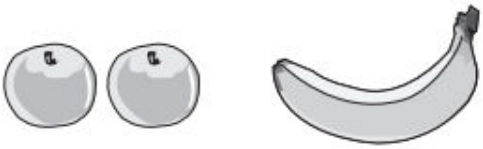

A shop sells fruit.

Chen buys 2 apples and 3 bananas.

He pays £2.35

Megan buys 2 apples and 1 banana.

She pays £1.25

How much does **one** banana cost?

Show your working

24i

24ii

2 marks

Key Stage 2: 2015 Paper B

1.

3 These are some prices in a fish and chip shop.

Fish	£2.30	Peas	35p
Sausage	£1.80	Curry sauce	40p
Chips (small bag)	60p	Bread roll	30p
Chips (large bag)	90p	Pickled onion	28p

Alfie buys one fish, a large bag of chips and a pickled onion.

How much does he pay?

£

3a

1 mark

Megan buys a sausage and a bread roll.

Chen buys a small bag of chips and a curry sauce.

How much **more** does Megan pay than Chen?

Show your working

£

3bi

3bii

2 marks

Key Stage 2: Paper 2 and 3 Reasoning - Sample

1.

8

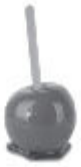

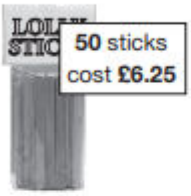

One toffee apple needs:
1 stick,
100g of sugar,
1 apple.

50 sticks cost **£6.25**

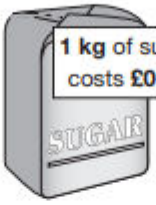

1 kg of sugar costs **£0.99**

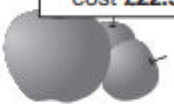

100 apples cost **£22.50**

Children buy just enough sticks, sugar and apples to make **100** toffee apples.

They sell all 100 toffee apples for **£1 each**.

The profit goes to charity.

Work out how much money goes to charity.

Show your method

£

3 marks

Key Stage 2: 2016 Paper 2 Reasoning - Sample

1.

8

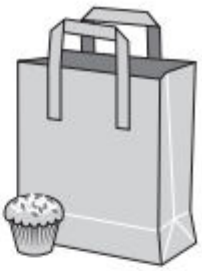

Maria bakes cakes and sells them in bags.

She uses this formula to work out how much to charge for one bag of cakes.

Cost = number of cakes × 20p + 15p for the bag

How much will a bag of 12 cakes cost?

£

1 mark

Olivia buys a bag of cakes for £5.15

Use the formula to calculate how many cakes are in the bag.

Show your method

cakes

2 marks

Key Stage 2: 2016 Paper 2 Reasoning - Sample

2.

16 Large pizzas cost £8.50 each.

Small pizzas cost £6.75 each.

Five children together buy one large pizza and three small pizzas.

They share the cost equally.

How much does each child pay?

Show your method

£

2 marks

Key Stage 2: 2016 Paper 3 Reasoning - Sample

1.

4

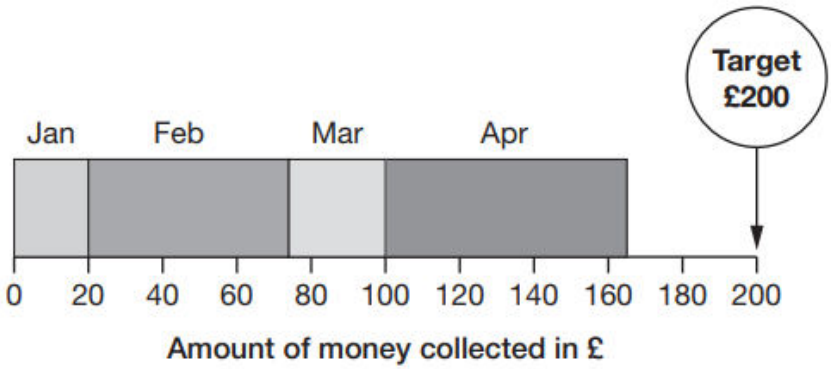

A school plans to collect £200 between January and May.

This chart shows how much they collected by the end of April.

Write the name of **each** month where they collected more than £50

_____ 1 mark

How much money did they collect in February and March **altogether**?

£ _____ 1 mark

Key Stage 2: 2016 Paper 3 Reasoning - Sample

2.

9

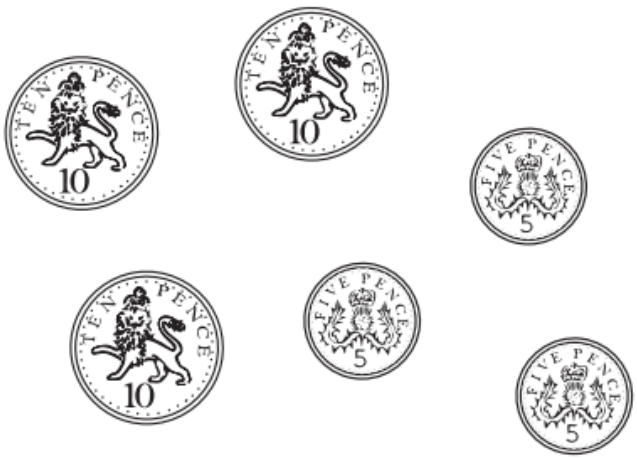

The mass of a 10p coin is 6.5g.

The mass of a 5p coin is half the mass of a 10p coin.

What is the mass of these six coins **altogether**?

Show your method

g

2 marks

Key Stage 2: 2016 Paper 2 Reasoning

1.

9

6 pencils cost **£1.68**

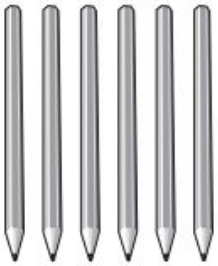

3 pencils and 1 rubber cost **£1.09**

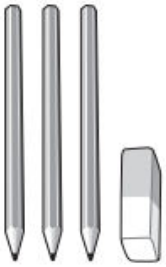

What is the cost of **1 rubber**?

Show your method

2 marks

Key Stage 2: 2016 Paper 2 Reasoning

2.

19 Miss Mills is making jam to sell at the school fair.

Strawberries cost £7.50 per kg.

Sugar costs 79p per kg.

10 glass jars cost £6.90

She uses 12 kg of strawberries and 10 kg of sugar to make 20 jars full of jam.

Calculate the total cost to make 20 jars full of jam.

Show your method

£

3 marks

Key Stage 2: 2016 Paper 3 Reasoning

1.

8

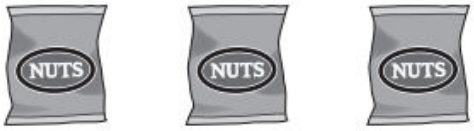

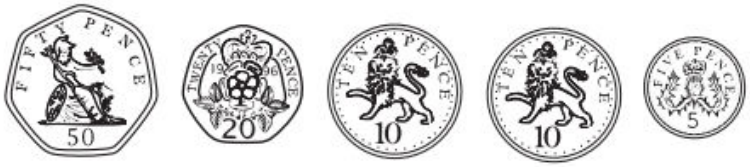

Olivia buys three packets of nuts.

She pays with a **£2 coin**.

This is her change.

What is the cost of **one** packet of nuts?

Show your method

2 marks

Key Stage 2: 2016 Paper 3 Reasoning

2.

20 Lara had some money.

She spent £1.25 on a drink.

She spent £1.60 on a sandwich.

She has **three-quarters** of her money left.

How much money did Lara have to **start with**?

Show your method

£

2 marks

Key Stage 2: 2017 Paper 2 Reasoning

1.

13

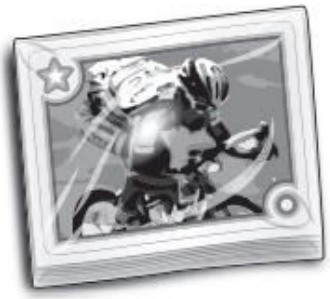

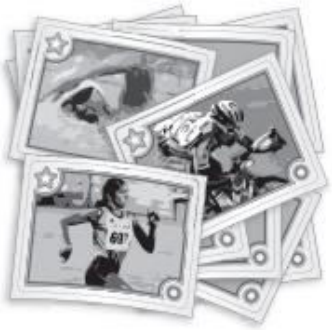

Ally and Jack buy some stickers.

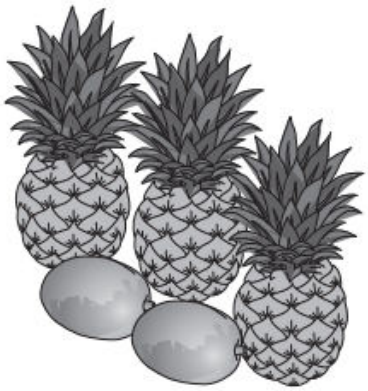

Pack of 12 stickers
£10.49

12 stickers
99p each

Ally buys a pack of 12 stickers for £10.49

Jack buys 12 single stickers for 99p each.

How much more does Jack pay than Ally?

Show your method

£

2 marks

Key Stage 2: 2017 Paper 2 Reasoning

2.

19 Amina posts three large letters.

The postage costs the same for each letter.

She pays with a £20 note.

Her change is £14.96

What is the cost of posting **one** letter?

Show your method

£

2 marks

Key Stage 2: 2017 Paper 3 Reasoning

1.

2 A group of friends earns £80 by washing cars.

They share the money **equally**.

They get £16 each.

How many friends are in the group?

1 mark

Key Stage 2: 2017 Paper 3 Reasoning

2.

5 The children at Farmfield School are collecting money for charity.

Their target is to collect £360

So far they have collected £57.73

How much **more** money do they need to reach their target?

£

1 mark

Key Stage 2: 2017 Paper 3 Reasoning

3.

14 3 pineapples cost the same as 2 mangoes.

One mango costs £1.35

How much does **one** pineapple cost?

Show your method

£

2 marks

Key Stage 2: 2018 Paper 2 Reasoning

1.

18 Last year, Jacob went to four concerts.

Three of his tickets cost £5 each.

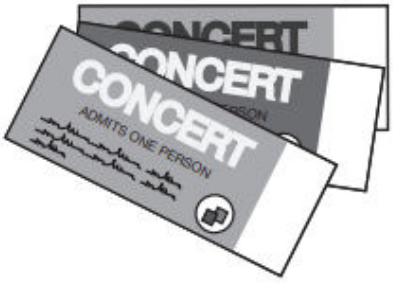

The other ticket cost £7

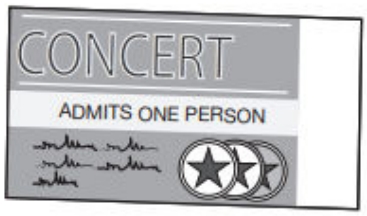

What was the **mean** cost of the tickets?

Show your method

£

2 marks

Key Stage 2: 2019 Paper 2 Reasoning

1.

11 Amina is shopping.

She says,

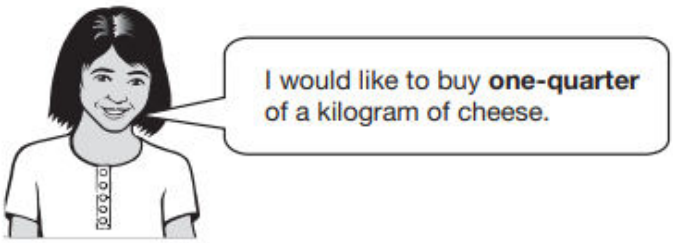

Write one-quarter on the scales as a decimal.

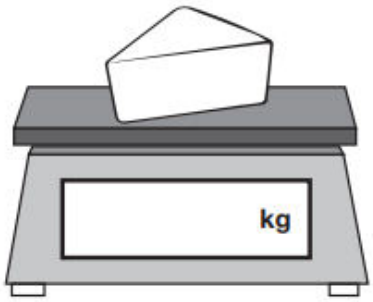

1 mark

The cheese costs £1.35

Amina pays with a £2 coin.

How much change should Amina get?

1 mark

Key Stage 2: 2019 Paper 3 Reasoning

1.

1

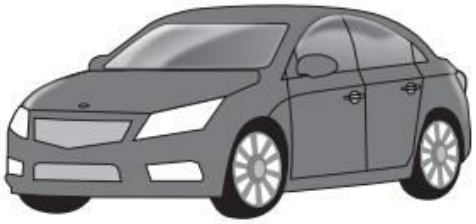

The **original** price of this car is £8,999

Sale
£1,100 off

What is the **sale** price of the car?

£

1 mark

Key Stage 2: 2019 Paper 3 Reasoning

1.

6 John buys one toy car and one pack of stickers.

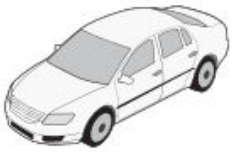

£1.49

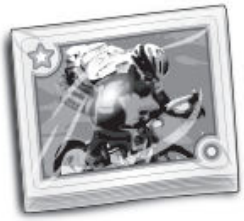

£1.64

He pays with a **£10** note.

How much change does John get?

Show your method

£

2 marks

Key Stage 2: 2019 Paper 3 Reasoning

2.

16

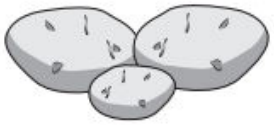

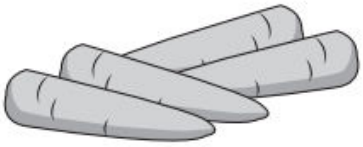

potatoes
£1.50 per kg

carrots
£1.80 per kg

Jack buys $1\frac{1}{2}$ kg of potatoes and $\frac{1}{2}$ kg of carrots.

How much **change** does he get from **£5**?

Show your method

£

2 marks